Frond Maths
Teacher Answer Sheet

Count and Colour

Read the number and colour the correct number of fronds in each row

3

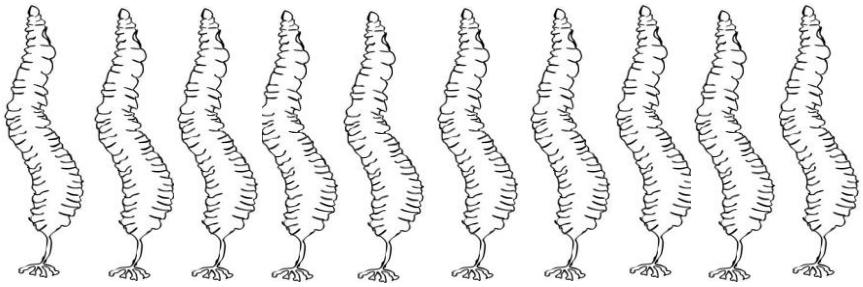

8

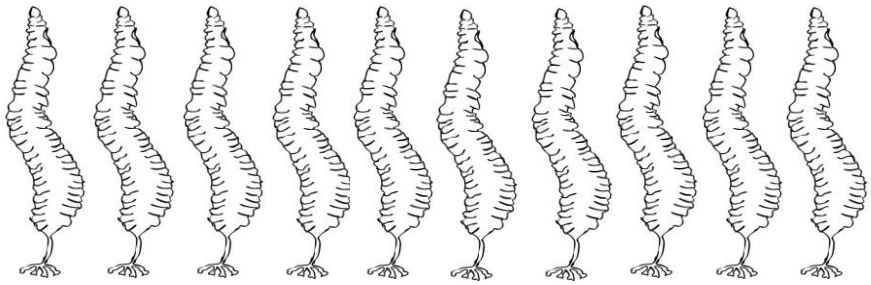

Frond Addition

Write down the answers in the box

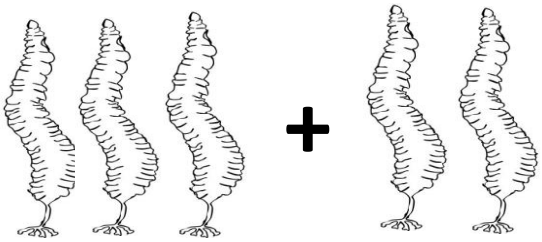

+ = **5**

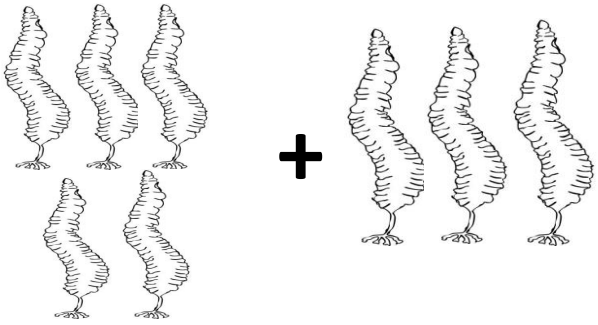

+ = **8**

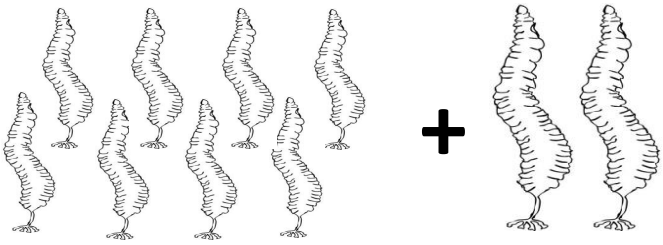

+ = **10**

Frond Maths
Teacher Answer Sheet

Frond Addition

Write down the answers in the box

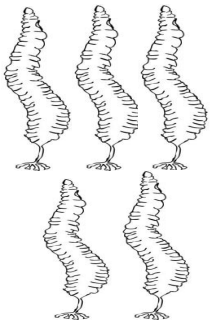 + 5 = 10

12 + 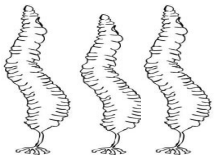 = 15

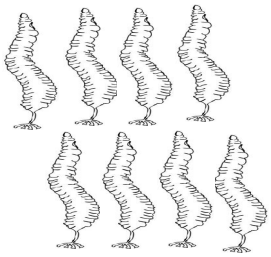 + 4 = 12

4 + 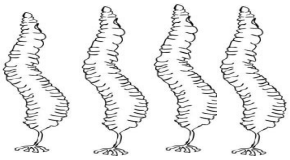 = 8

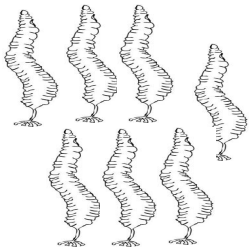 + 1 = 8

12 + 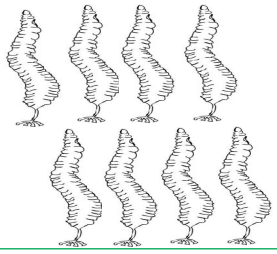 = 20